Drawing Lines of Symmetry

Home Link 2-12

NAME DATE TIME

SRB XXX

1.

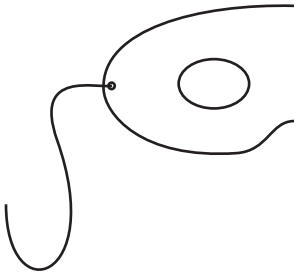

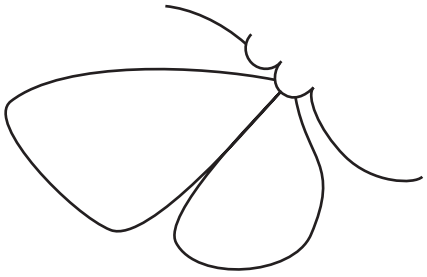

Draw the other half of each picture to make it symmetrical. Use a straightedge to form the line of symmetry.

2.

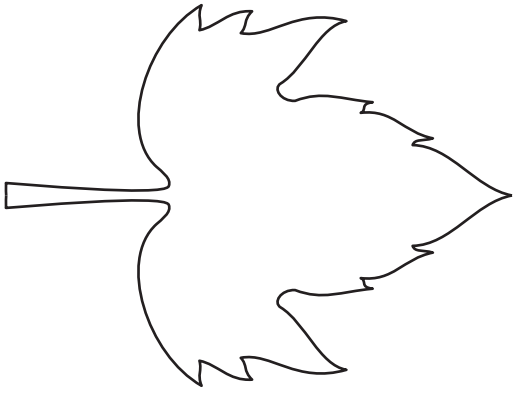

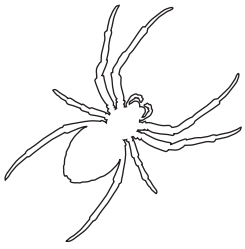

Draw a line of symmetry for each figure.

3. List four items in your home that are symmetric. Pick one item and draw it below, including at least one line of symmetry.

Item: _____ Item: _____ Drawing:

Item: _____ Item: _____

Practice

4. _____ = 2,767 + 3,254

5. 193 + 6,978 = _____

6. 7,652 − 5,388 = _____

7. _____ = 4,273 − 1,678

Copyright © McGraw-Hill Education. Permission is granted to reproduce for classroom use.